Below is the way Amir highlighted the drawings and found the number of gray stones in Sizes 3 and 9.

Size 3

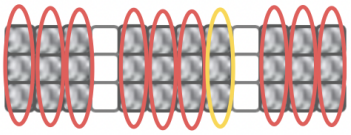

Size 9

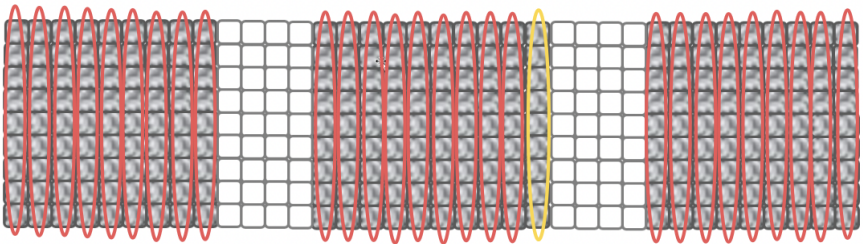

1. Describe how you think Amir is thinking about the gray stones.

"Worksheet: Algebraic Expressions Unit, Lesson 5, Episode 2" by MathTalk is licensed under CC BY-NC-SA 4.0

2. Apply Amir's method to find the number of gray stones in Size 5.

Size 5

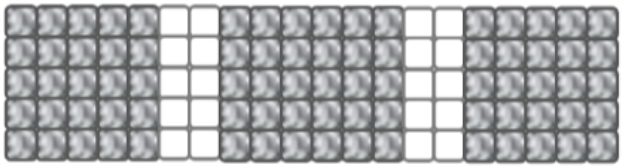

"Worksheet: Algebraic Expressions Unit, Lesson 5, Episode 2" by MathTalk is licensed under CC BY-NC-SA 4.0